A

POLYGONS ARE CLASSIFIED BY:

1. NUMBER OF SIDES
2. NUMBER OF VERTICES
3. NUMBER OF ANGLES

Word Bank:

Decagon (10)
Heptagon (7)
Hexagon
Nonagon (9)
Octagon
Pentagon
Quadrilateral
Triangle

Shape Name	Sides	Vertices
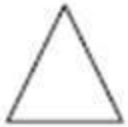 _____		
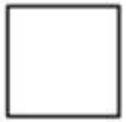 _____		
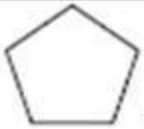 _____		
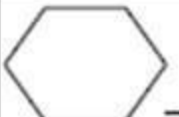 _____		
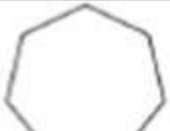 _____		
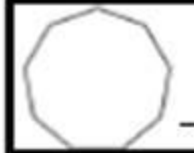 _____		
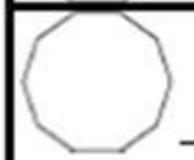 _____		